Exercise 12 Name

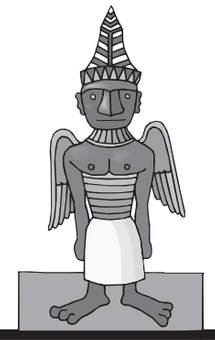

Find the path from 0, counting by 10s

Find the path from 5, counting by 2s
Count as high as you can!

0	10		3			17	15	5	3
5	20	6	8	10	12		13	7	8	9
	30	40	50	60	70		11	9	
1	5			2	80	90	20		0	8
	2		7		6	3	22	24	

© Copyright 2009-2014 AnsMar Publishers, Inc.

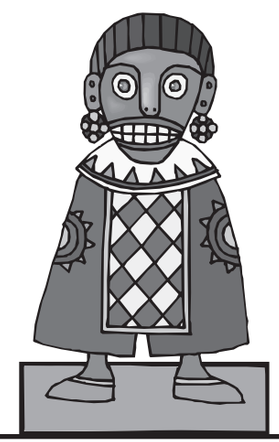

Find the path from 4, counting up by 1s
Count as high as you can!

	2	4	3	
	4	5	6	4
7	3		7	
	8	15	8	
20		10	9	

Find the path from 10 to 0, counting down by 5s, then count up by 5s as high as you can.

	3	10	5	
11	6	8	0	9
3	4		5	
	20	15	10	9
	2	7		3

© Copyright 2009-2014 AnsMar Publishers, Inc.